Name _____

Measuring in Nonstandard Units

Find these objects.

About how many long is each one?

Estimate. Then use to measure.

	Objects	Estimate	Measurement
1.	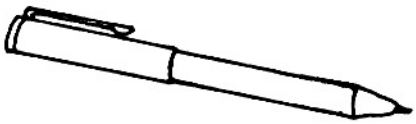	about _____	about _____
2.	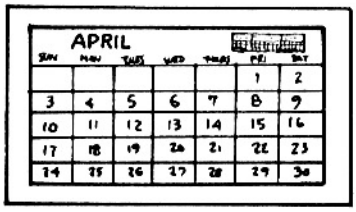	about _____	about _____
3.	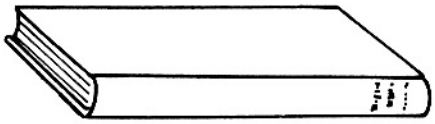	about _____	about _____
4.	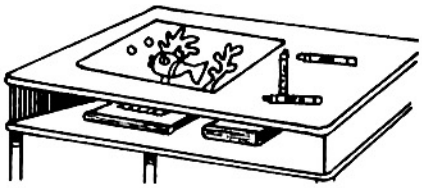	about _____	about _____

Reasoning

5. What if you used a to measure the objects? Would you use more or more ? Ring the answer.

more more

© Harcourt Achieve Inc. All rights reserved.

Measuring in Nonstandard Units

Answer Key

1.–4. Answers will vary.
5. Ring second answer.

© Harcourt Achieve Inc. All rights reserved.

Meet your state standards with free blackline masters and links to other materials at **www.HarcourtAchieve.com/AchievementZone**. **Click Steck-Vaughn Standards**.