Name _____ Date _____

Graphing Data

○	𝍸
△	𝍸 III
□	III

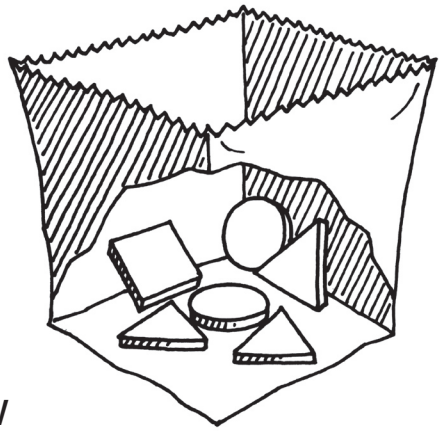

Read the table. Now fill in the graph below to show how many times each shape was picked.

Color Graph

○										
△										
□										
0	1	2	3	4	5	6	7	8	9	10

2. Which shape was picked most often? _____

3. How many picks were made in all? _____ picks

Story Corner

4. Write a question about a graph. Give it to a friend to answer.

_____

_____

_____

_____

© Harcourt Achieve Inc. All rights reserved.

Graphing Data

Answer Key

1. Check graphs.
2. triangle
3. 16
4. Questions will vary.

© Harcourt Achieve Inc. All rights reserved.

Meet your state standards with free blackline masters and links to other materials at
www.HarcourtAchieve.com/AchievementZone
Click Steck-Vaughn Standards.