Name _____ Date _____

My Fair Share

Circle the ones that show equal shares.

1.

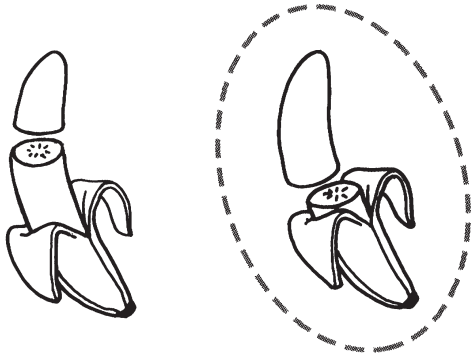

2.

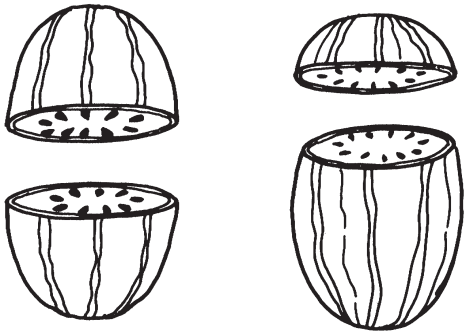

3.

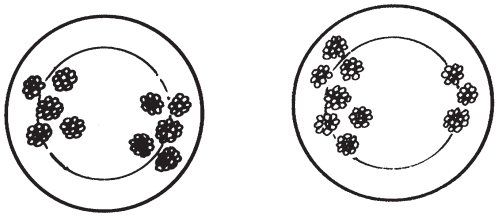

4.

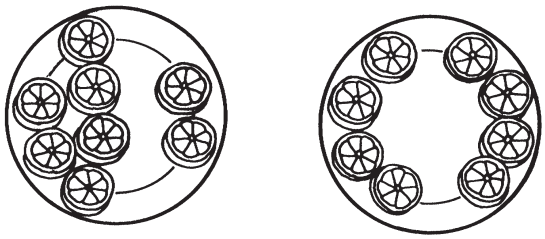

5.

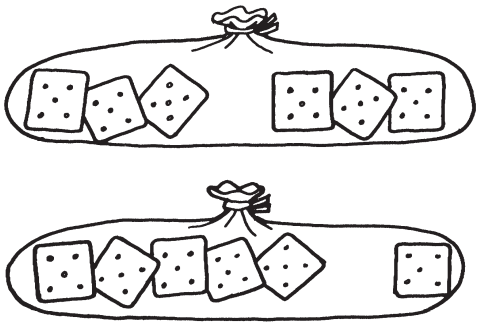

6.

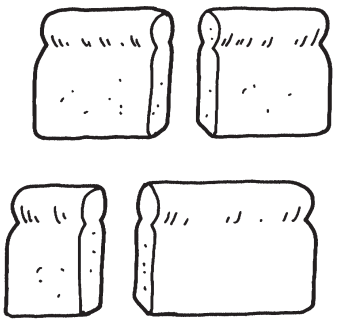

Real World Connection

Solve.

7.

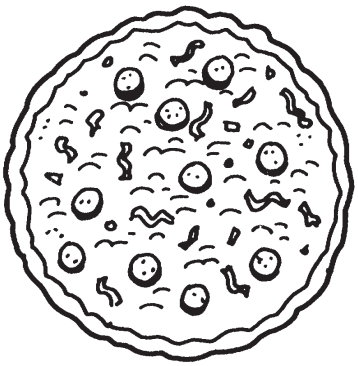

Jim and Rhonda want equal shares of pizza. How should the pizza be cut? Draw a line to show equal parts.

© Harcourt Achieve Inc. All rights reserved.

My Fair Share

Answer Key

1.–6. Check to see that equal parts were circled.
7. Check to see that the pizza shows equal parts.

© Harcourt Achieve Inc. All rights reserved.

Meet your state standards with free blackline masters and links to other materials at
www.HarcourtAchieve.com/AchievementZone
Click Steck-Vaughn Standards.