Name _____ Date _____

Attributes of Solids

Ring the shape of each object's top.

1.

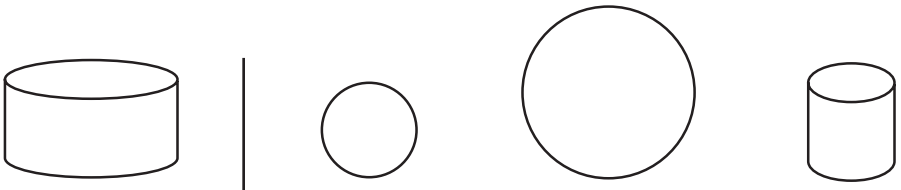

2.

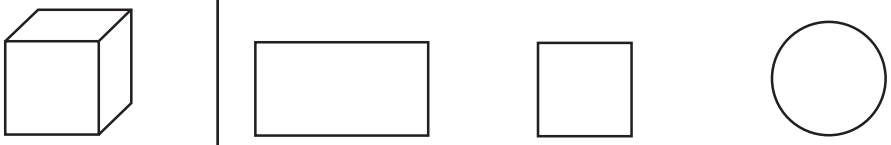

3.

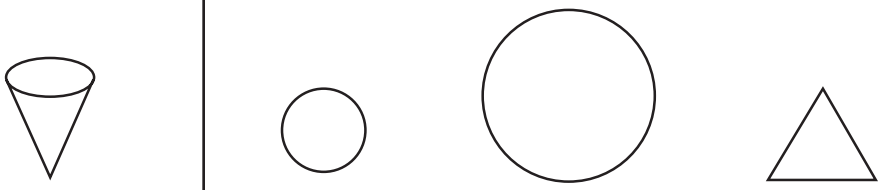

4.

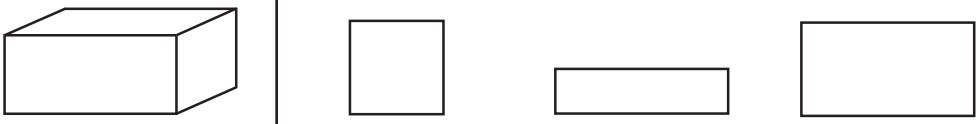

5.

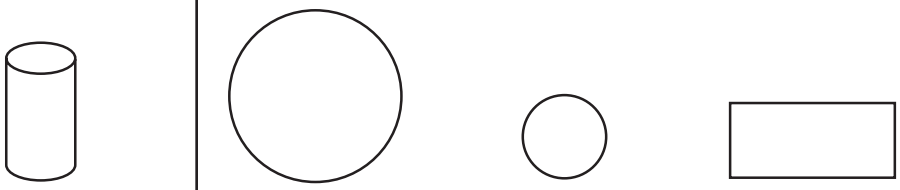

6.

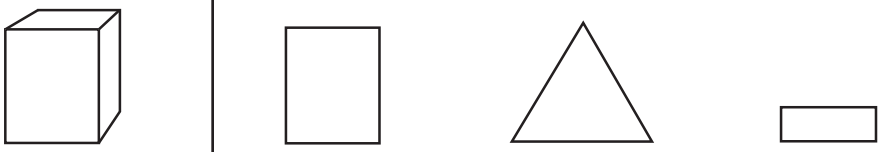

7.

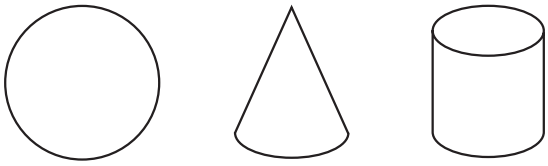

Ring the shape that has no top or bottom.

Check answers with Wooden or Plastic Geometric Solids.

© Harcourt Achieve Inc. All rights reserved.

Attributes of Solids

Answer Key

1. second circle
2. square
3. first circle
4. last rectangle
5. second circle
6. last rectangle
7. circle

© Harcourt Achieve Inc. All rights reserved.

Meet your state standards with free blackline masters and links to other materials at
www.HarcourtAchieve.com/AchievementZone
Click Steck-Vaughn Standards.