Name _____ Date _____

Matching Plane Shapes to Solids

Match the plane shape to the solid.

1. 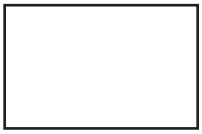

2. 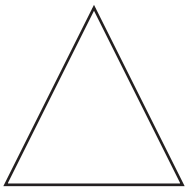

3. 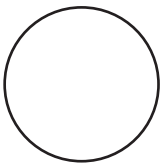

4. 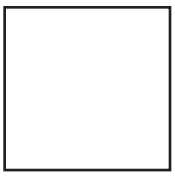

a. 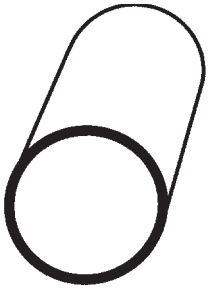

b. 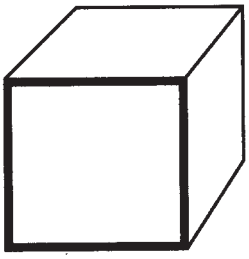

c. 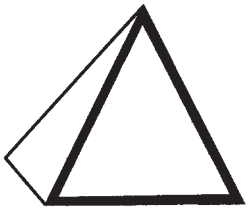

d. 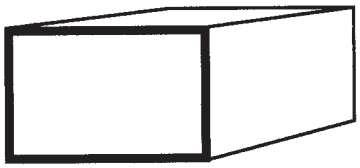

5. Count the 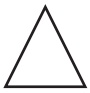 . Write how many.

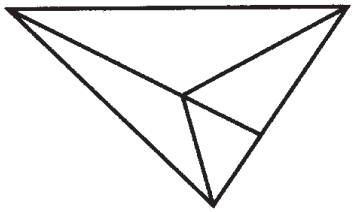

_____

Match shapes to Wooden or Plastic Geometric Solids.

© Harcourt Achieve Inc. All rights reserved.

Matching Plane Shapes to Solids

Answer Key

1. D
2. C
3. A
4. B
5. 8

© Harcourt Achieve Inc. All rights reserved.

Meet your state standards with free blackline masters and links to other materials at
www.HarcourtAchieve.com/AchievementZone
Click Steck-Vaughn Standards.